Math 116 — Practice for Exam 1

Generated September 15, 2020

Name: _____

Instructor: _____ Section Number: _____

---

1. This exam has 4 questions. Note that the problems are not of equal difficulty, so you may want to skip over and return to a problem on which you are stuck.
2. Do not separate the pages of the exam. If any pages do become separated, write your name on them and point them out to your instructor when you hand in the exam.
3. Please read the instructions for each individual exercise carefully. One of the skills being tested on this exam is your ability to interpret questions, so instructors will not answer questions about exam problems during the exam.
4. Show an appropriate amount of work (including appropriate explanation) for each exercise so that the graders can see not only the answer but also how you obtained it. Include units in your answers where appropriate.
5. You may use any calculator except a TI-92 (or other calculator with a full alphanumeric keypad). However, you must show work for any calculation which we have learned how to do in this course. You are also allowed two sides of a $3'' \times 5''$ note card.
6. If you use graphs or tables to obtain an answer, be certain to include an explanation and sketch of the graph, and to write out the entries of the table that you use.
7. You must use the methods learned in this course to solve all problems.

Semester	Exam	Problem	Name	Points	Score
Fall 2019	1	2		14	
Winter 2020	1	5	heart rate	10	
Winter 2019	1	5		9	
Fall 2016	1	4		15	
Total				48	

Recommended time (based on points): 43 minutes

2

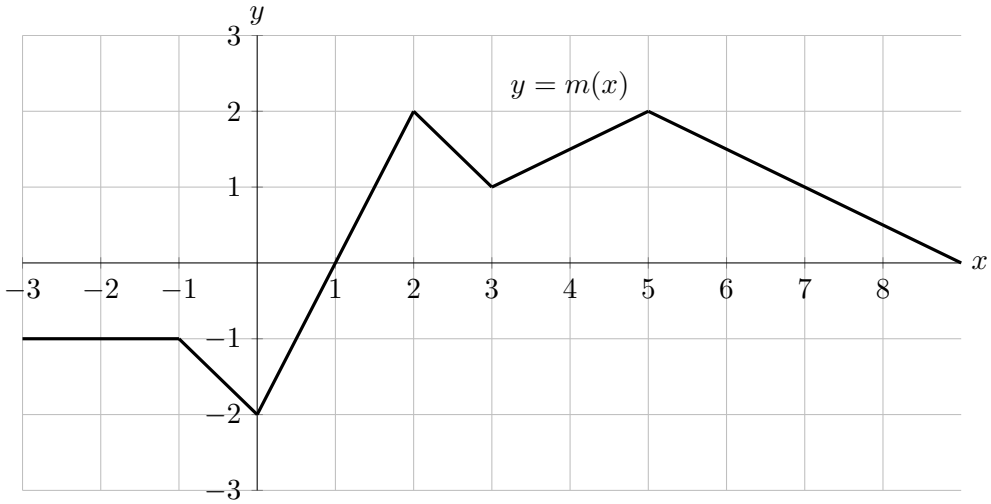

. [14 points] Part of the graph of a continuous, piecewise-linear function $m(x)$ is given below. The domain of $m(x)$ is all real numbers.

Let:

- $F(x) = \int_1^x m(t)\,dt$
- $G(x) = \int_2^{x/2} m(t)\,dt$
- $H(x)$ is an antiderivative of $m(x)$ with $H(2) = 8$.

You do not need to show work for this problem.

a. [11 points] Find the following values. If it is not possible to do so based on the information provided, write "NI". If the value does not exist, write "DNE".

(i) $F(1) =$ _____

(ii) $F(3) =$ _____

(iii) $F(-2) =$ _____

(iv) $F'(4) =$ _____

(v) $G(2) =$ _____

(vi) $G(6) =$ _____

(vii) $G'(8) =$ _____

(viii) $H(3) =$ _____

(ix) $H(10) - F(10) =$ _____

b. [3 points] On which of the following intervals is $H(x)$ concave up on the entire given interval? Circle <u>all</u> correct answers.

$(0, 2)$ $(1, 3)$ $(2, 5)$ $(3, 5)$ NONE OF THESE

5

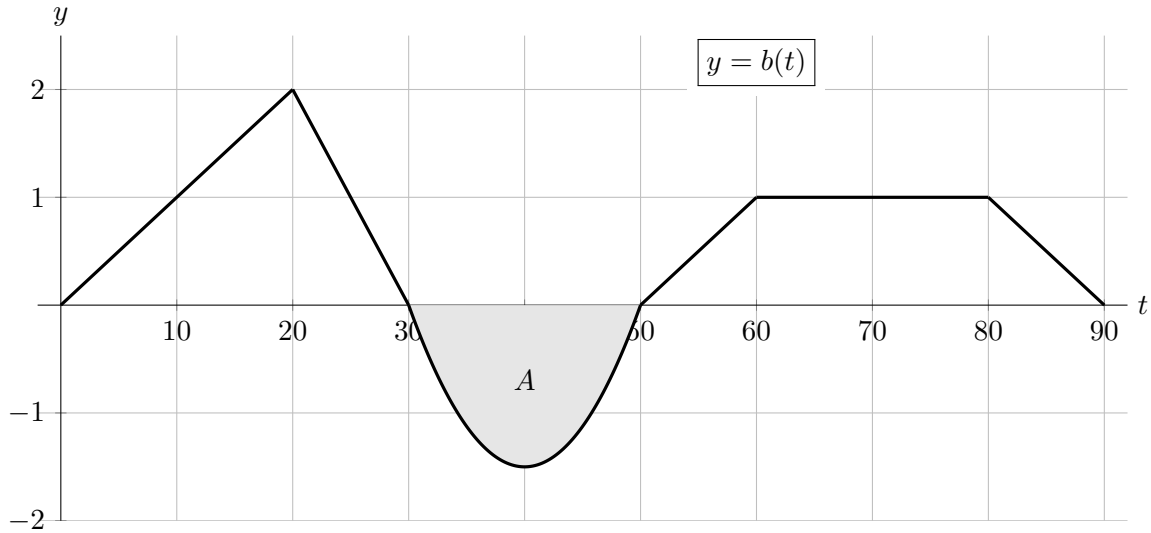

. [10 points] After a long day filming a space walk scene for a movie, an actress attends a loud rock concert. Her fancy new watch monitors her stress levels during the concert. Among other data, it outputs the rate of change in her heart rate. Let $b(t)$ be the rate of change in her heart rate (in beats/minute^2) t minutes after the concert begins.
A graph of $b(t)$ is given below. The area of the shaded region A is 20.

Let $B(t)$ be the actress's heart beat (in beats per minute) t minutes after the concert begins. Suppose that her heart rate 60 minutes into the concert is 80 beats/minute.

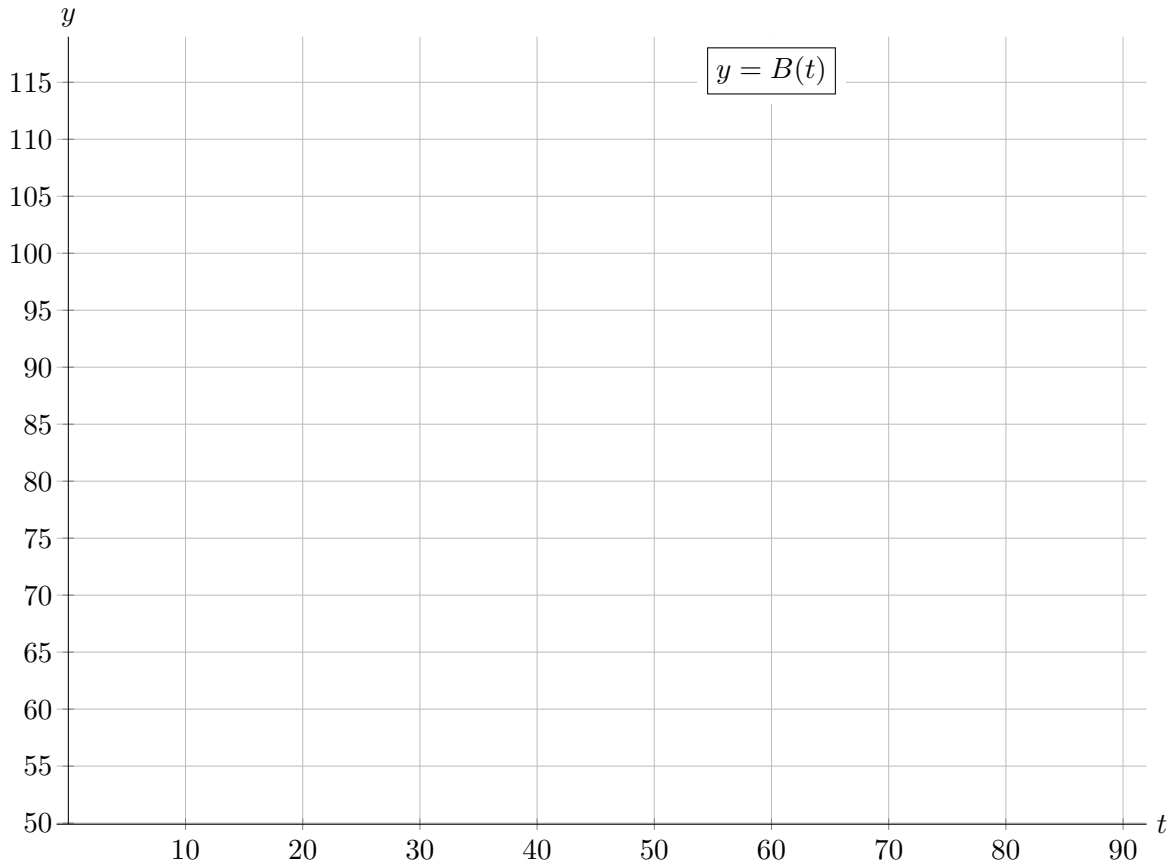

Sketch a detailed graph of $B(t)$ for $0 \leq t \leq 90$. Pay careful attention to where your graph is differentiable, increasing/decreasing, and concave up/concave down.

©2020 Univ of Michigan Dept of Mathematics
Creative Commons BY-NC-SA 4.0 International License

5. [9 points] Before calculators existed, it was a difficult task for scientists and engineers to compute values of special functions like logarithm. In this problem, we will use simple arithmetic operations to approximate the value of $\ln 2$.
Note that for $x > 0$,

$$\ln x = \int_1^x \frac{1}{t}\, dt.$$

a. [3 points] Approximate the integral $\displaystyle\int_1^2 \frac{1}{t}\, dt$ using LEFT(4). Write out each term in your sum.

Answer: _____

b. [3 points] Which of the following are equal to the LEFT(n) approximations for $\displaystyle\int_1^2 \frac{1}{t}\, dt$? Circle the <u>one</u> best answer.

i. $\displaystyle\frac{1}{n}\sum_{i=0}^{n-1} \frac{1}{i}$

ii. $\displaystyle\frac{1}{n}\sum_{i=0}^{n} \frac{1}{1+i/n}$

iii. $\displaystyle\frac{1}{n}\sum_{i=0}^{n-1} \frac{1}{1+i/n}$

iv. $\displaystyle\frac{1}{n}\sum_{i=1}^{n} \frac{1}{i}$

v. $\displaystyle\frac{1}{n}\sum_{i=n}^{n} \frac{1}{1+i/n}$

vi. $\displaystyle\frac{1}{n}\sum_{i=0}^{n} \frac{1}{1+1/n}$

c. [3 points] How many subintervals would be needed so that a scientist who lived before calculators were invented would be certain that the resulting left-hand Riemann sum approximates $\ln(2)$ to within 0.01? Justify your answer.

Answer: _____

4. [15 points] For this problem, m is a differentiable function with $m'(x) > 0$ for all x. The following table gives some values of m.

x	0	1	2	3	4	5	6	7	8
$m(x)$	0	2	3	4	6	9	10	11	12

a. [3 points] What is the average value of $m'(x)$ on $[1, 7]$?

b. [3 points] Use a left Riemann sum with 3 subdivisions to estimate $\int_2^8 m(x)\,dx$. Write out each term of your sum. Is this an overestimate or underestimate?

c. [3 points] Use a midpoint sum with 3 subdivisions to estimate $\int_0^{12} m^{-1}(y)\,dy$. Write out each term of your sum.

d. [6 points] Consider the region bounded by the y-axis, the line $y = 12$ and the curve $y = m(x)$. Write an integral that gives the volume of the solid obtained by rotating this region about the y-axis. Use a right Riemann sum with 2 subdivisions to estimate your integral. Write out each term of your sum.